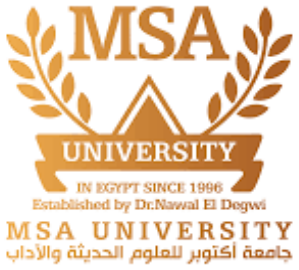

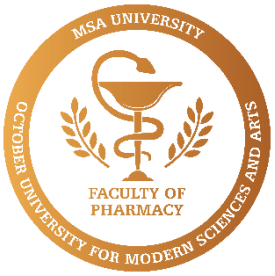

October University for Modern Sciences & Arts

Final Exam

Faculty	**Pharmacy**
Department	**Pharmacognosy**
Module Code	**PHG 112 (level 1)**
Module Title	**Pharmacognosy**
Semester	**Fall 2023**
Date	**13/1/ 2024**
Time Allowed	**2 hours**
Total Mark	**60 Marks**
No. of Pages	**3/ 3 (cover page is not included)**
Material provided	**----**
Equipment permitted	**Calculator**
Additional Instructions	**All answers must be in English otherwise they will not be considered**

No books, paper or electronic devices are permitted to be brought into the examination room other than those specified above.

October University for Modern Sciences and Arts | **PHG 112**
Faculty of Pharmacy- Pharmacognosy department | **Pharmacognosy**
Final Exam – Fall 2023 | **Time allowed: 2 hours**
Course Coordinators: Assoc Prof Dr Eman Sherien Dr.Ibrahim Ezz | **Date: 13/1/2024**

All questions are to be answered and illustrate your answer with a drawing when required. The exam contains three pages. ALL ANSWERS MUST BE IN THE ANSWER PAPER.

(60 marks)

Question 1: **In a tabular form mention the part used (0.5 mark), one main active constituent (0.5 mark), one use (0.5 mark), and a chemical test (0.5 mark), for the following drugs. (10 Marks, 2 marks each)**

Vinca, Star anise, Capsicum, Opium and Licorice

Question 2: Answer the following cases (27 marks)

I-A 23 years old female suffering from migraine and fungal infection. (6 marks)

1- Recommend **a drug** to manage her migraine (1 mark), mention **its main active constituents** (1 mark)**, and how can you test for these active constituents** (1 mark).
2- Suggest a drug to treat her fungal infection (1 mark), mention **its main active constituents** (1 mark), **and the steps to test for these active constituents** (1 mark).

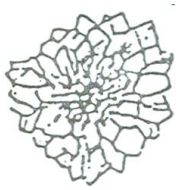

II- Mrs. Marwa (27 yrs.) was diagnosed with acute constipation. The following drug was prescribed to her. (6 marks)

1

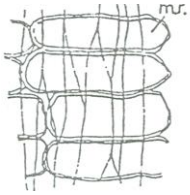

2

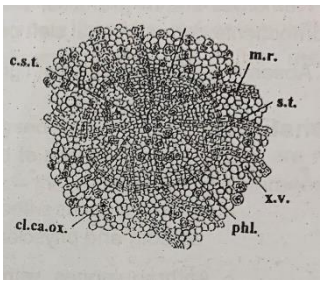

3

1- Identify the given key elements from (1-3). (1.5 marks, 0.5 mark each)

2-State **the name** (1 mark), **part used** (0.5 mark), and **main active constituents** (1 mark) of this drug.

3-How can you confirm by a laboratory test the identity of this drug? (1 mark)

4- Criticize the appropriateness of taking the medication while pregnant.. (1 mark)

III- A 50-year-old male presents to the clinic suffering from vitiligo. (4 marks)

a- Suggest a **drug name** (1 mark) that is likely to be efficient in the treatment regimen and mention **its main active constituents** (1 mark).
b- How would you test for this drug? (1 mark)
c- How can you differentiate between this drug and its other species? (1 mark)

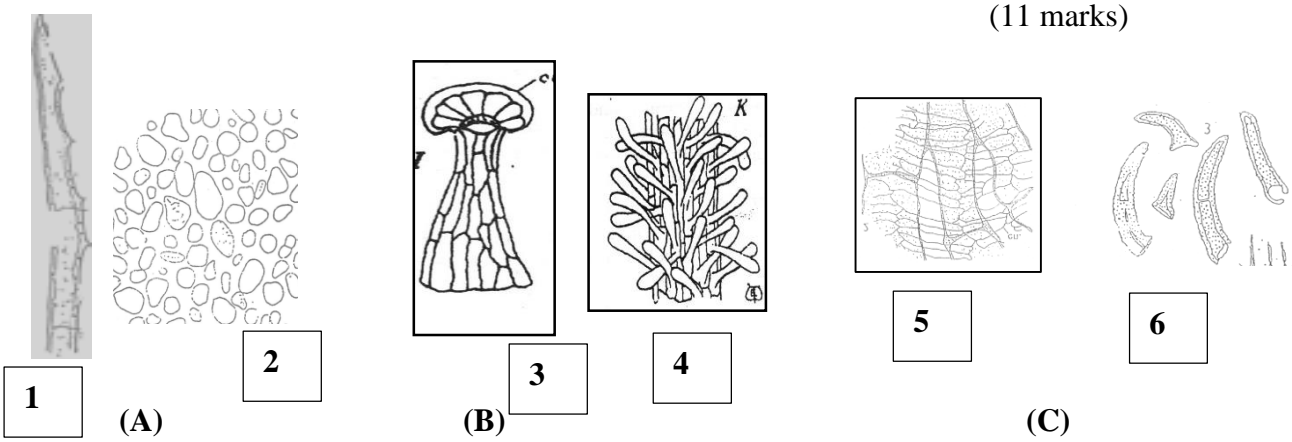

IV-A medicinal company has started the production of an anti-emetic drug during pregnancy. The quality control unit was supplied with the shown samples (A, B&C) before starting the synthesis**.** (11 marks)

1- Identify **the name of** drug (A),(B), and (C) (1.5 marks, 0.5 mark each) and the given **labels** from (1-6) (3 marks, 0.5 marl each).
2- For each drug, mention the **part used**, the **main active constituent** **and the steps to test for these active constituents** (4.5 marks, 1.5 marks each)

3- How would you destroy the pungency of drug (A)? (1 mark)

4-As a quality control specialist, which drug from (A-C) is the best choice for this preparation? (1 mark)

Question 3:
Complete the given table, then answer the following questions: (10 marks/0.5 mark each)

	Drug name	**Part used**	**Main active constituent**	**One use**	**Chemical test**
A		**oleo-gum-resin**			
B	**Hemlock**				
C				**used as a coloring matter for tooth-pastes**	
D			**ephedrine**		
E		**the pithy pulp of a pepo fruit**			

Question 4: Enumerate two of each of the following: **(5 marks, 0.5 mark for each sentence)**

a- Bulk laxative drugs.
b- Hallucinogenic drugs.
c- Branching of aerial stems.
d- Seeds with the same type of embryo.
e- Antihypertensive drugs from different organs.
f- Circulatory stimulant drugs.

g- Drugs safe during pregnancy.
h- Different characters of family Apiaceae.
i- Different drugs that are added to purgative preparations to prevent the gripping effect.
j- Seeds decrease cholesterol.

Question 5:

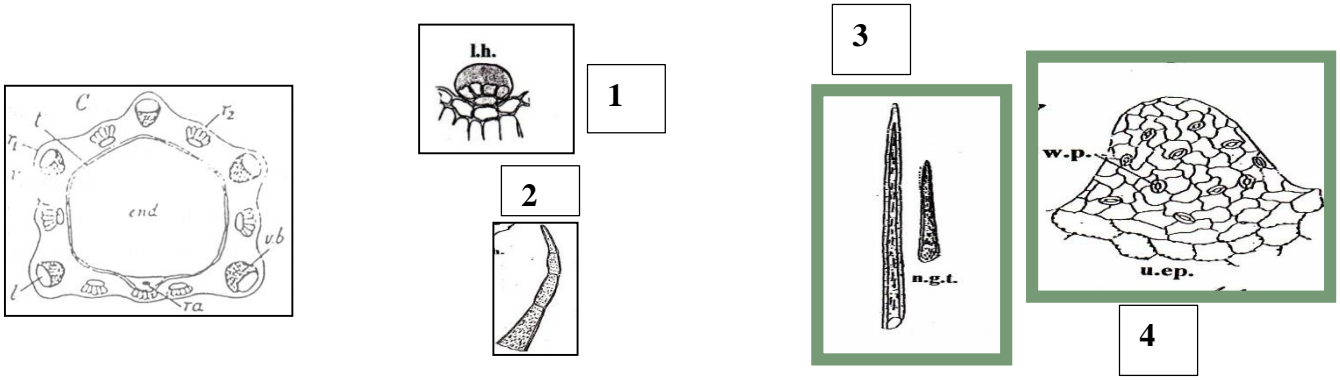

You are supplied with a tea bag composed of three drugs detected from the following drawings: **(8 marks)**

(A) **(B)** **(C)**

a) Suggest **ONE** common medicinal use for this mixture. (1 mark)

b) Identify the key elements (1-4) (2 marks, 0.5 each), then identify the corresponding drugs (A, B &C). (1.5 marks)

c) For drugs **(A & C)**, mention the **part used** (1 mark)**, main active constituent** (1 mark) **and the steps to test for these active constituents** (1.5 mark). (3.5 marks)

---------- **End of questions**